Five Minutes Past the Hour

1. Underneath each clock, write the time shown in words.

a.

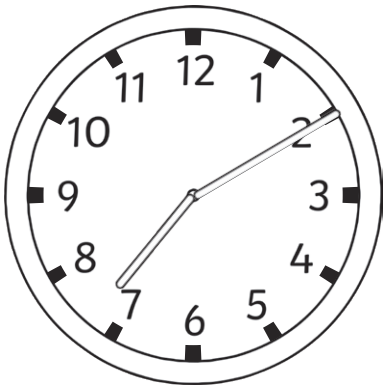

_____ minutes past _____

b.

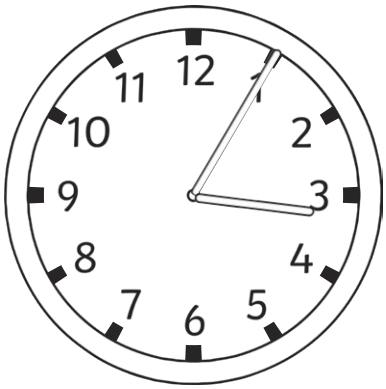

_____ minutes past _____

c.

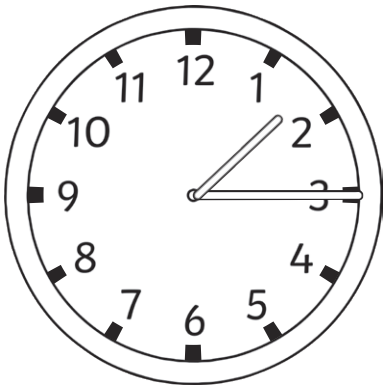

_____ past _____

d.

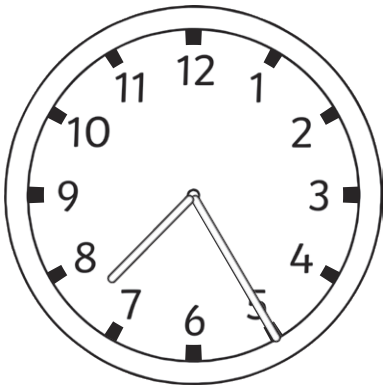

_____ minutes past _____

e.

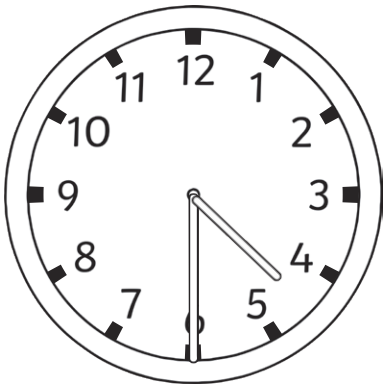

_____ past _____

f.

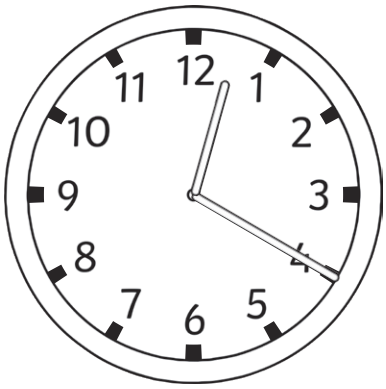

_____ minutes past _____

visit twinkl.com

2. Use a ruler to draw hands on the clock faces to show these times.

a.

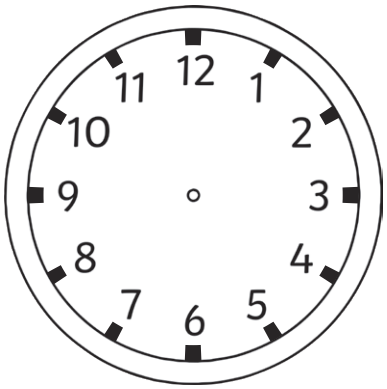

five minutes past twelve

b.

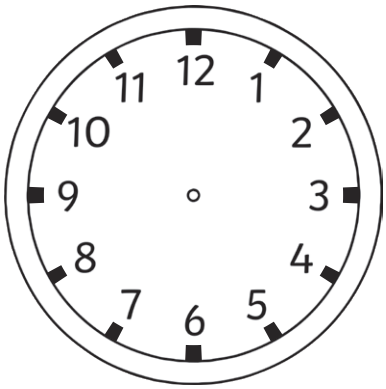

quarter past six

c.

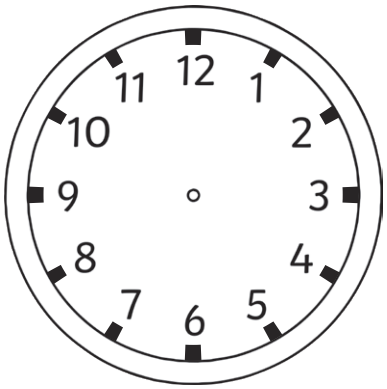

twenty minutes past eleven

d.

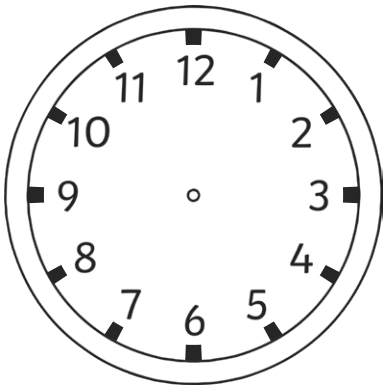

ten minutes past eight

e.

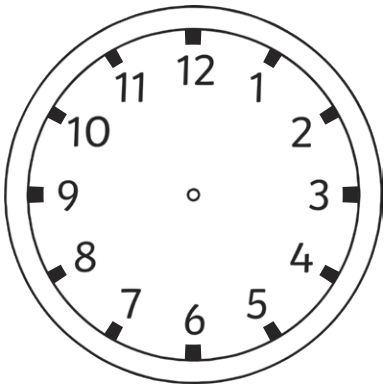

twenty-five minutes past three

f.

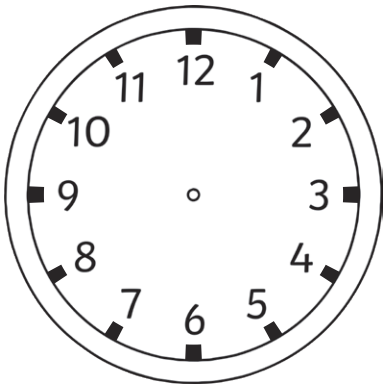

half past two

visit twinkl.com