Five Minutes Past the Hour

1. Underneath each clock, write the time shown in words.

a.

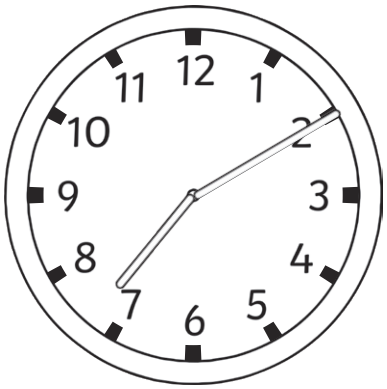

_____ minutes past seven

b.

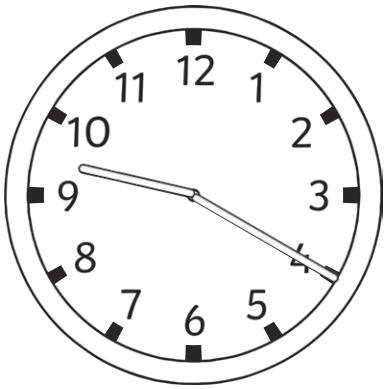

twenty minutes past _____

c.

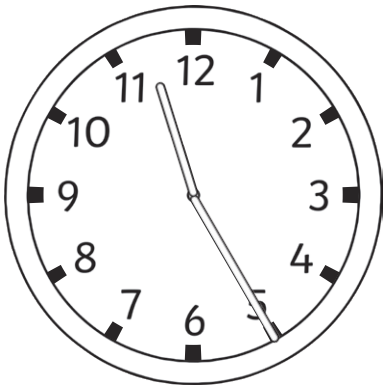

twenty-five minutes past _____

d.

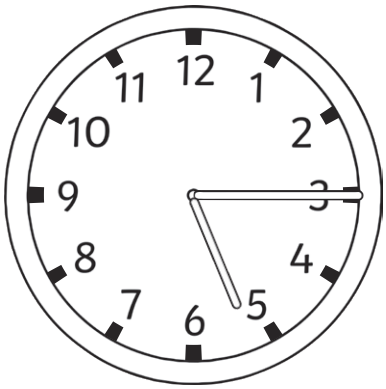

_____ past five

e.

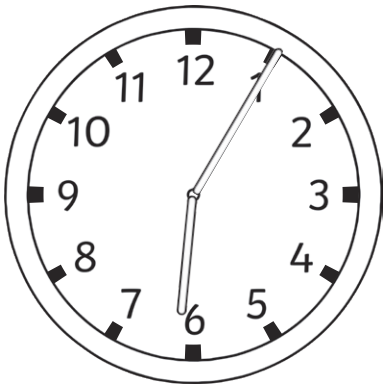

_____ minutes past _____

f.

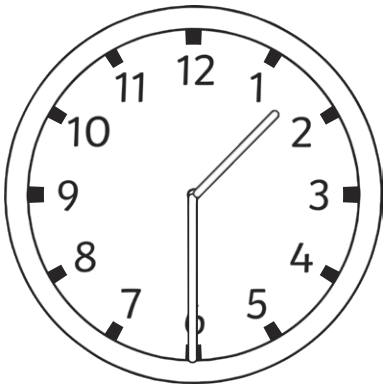

_____ past _____

visit twinkl.com

2. Use a ruler to draw hands on the clock faces to show these times. For some of the questions, the hour hand has been done for you

a.

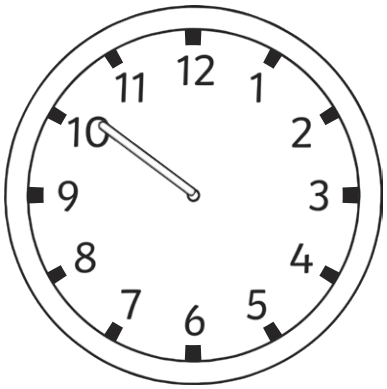

five minutes past ten

b.

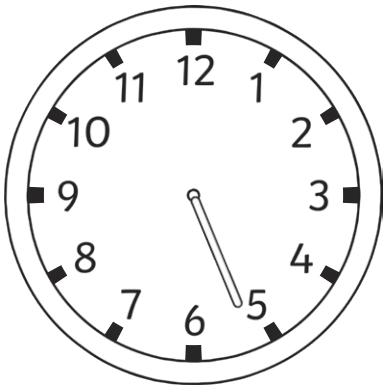

ten minutes past five

c.

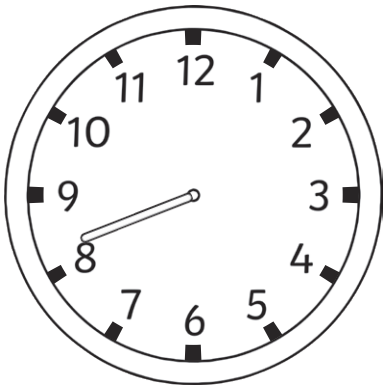

quarter past eight

d.

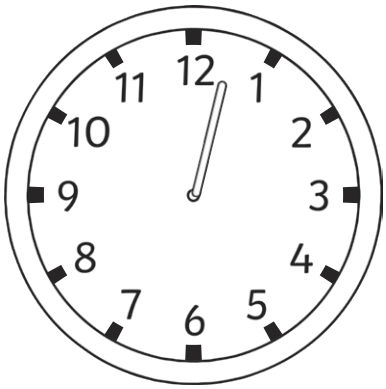

twenty minutes past twelve

e.

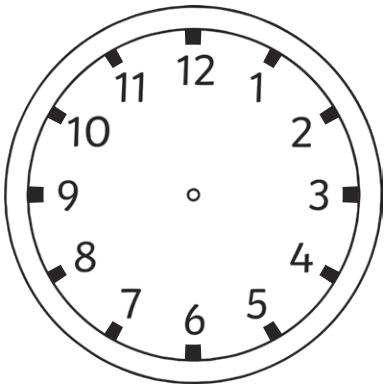

five minutes past five

f.

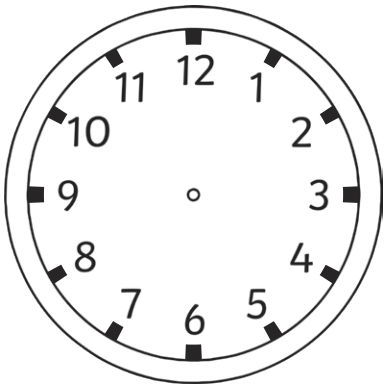

twenty-five minutes past seven

visit twinkl.com