

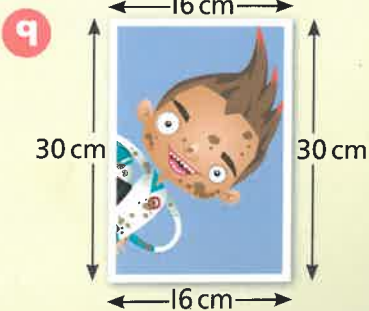





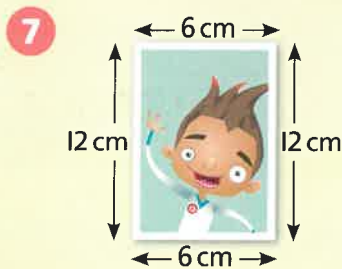



Measure the perimeter of each rectangle in centimetres. Then write it in metres.



Calculate the perimeter of each photo and write it in centimetres and then in metres.



THINK

Draw a rectangle with a perimeter of 28 cm.

I am confident with measuring and finding perimeters and converting centimetres into metres.