

1 Which triangles could each child be describing?



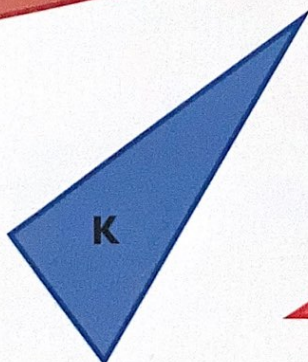


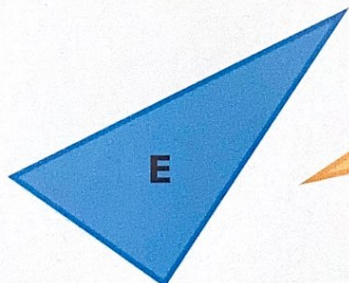


All of its sides **and** angles are equal.

It has only two equal sides and two equal angles.



None of its sides or angles are equal.

One of its angles is a right angle.



2 Draw another triangle which matches each description.