Chinese Money Wallets – How Many Pennies?

It is Chinese New Year and I am very lucky! I have been given some lucky money wallets. How many pennies are in each money wallet? Count the pennies and write the answer on the top of the envelope.

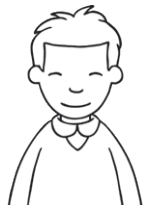

_____

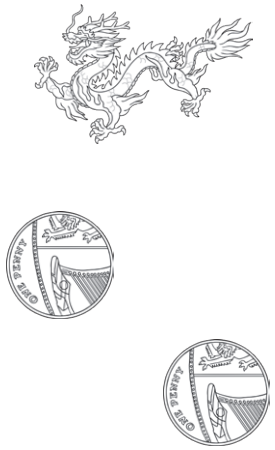

_____

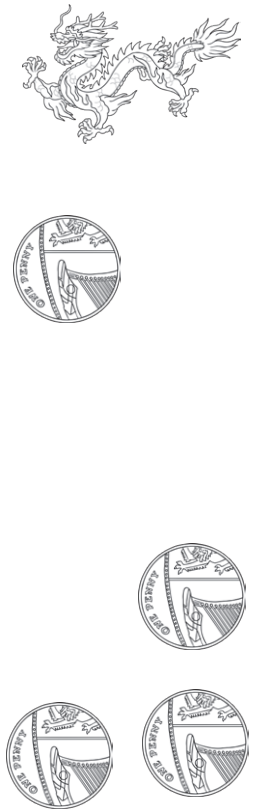

_____

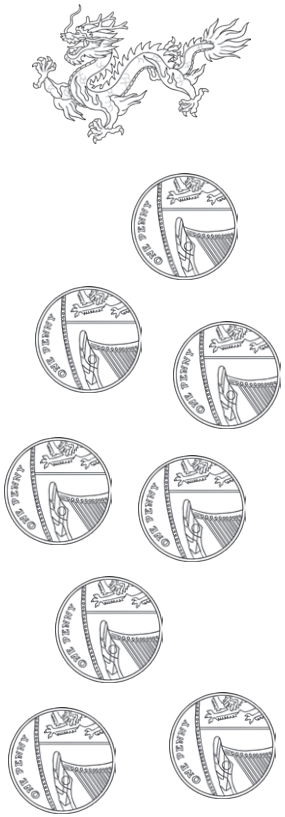

_____

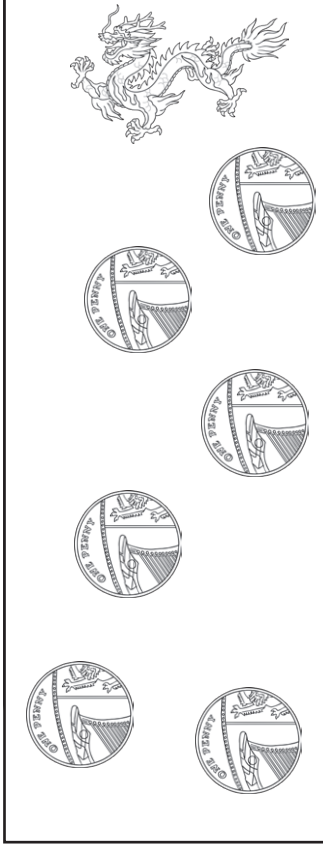

_____

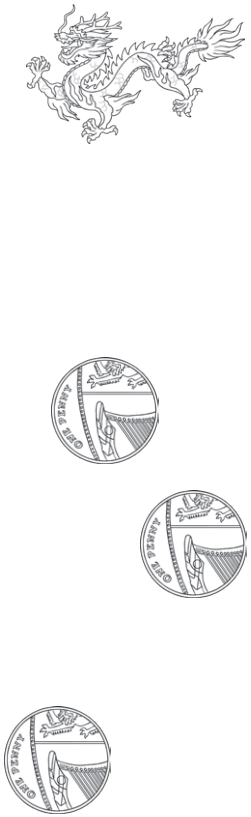

visit twinkl.com

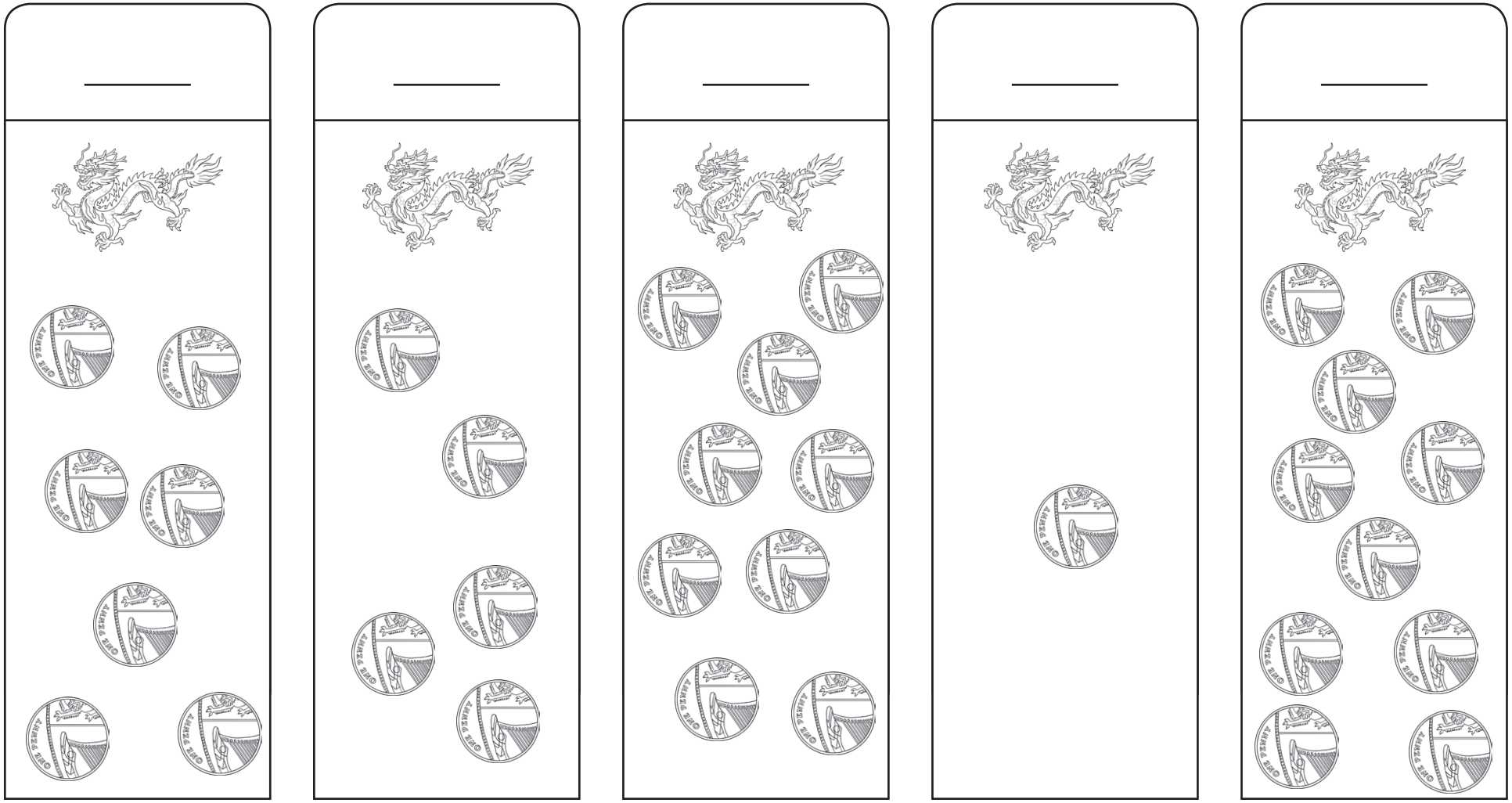

visit twinkl.com

Chinese Money Wallets – How Many Pennies?

It is Chinese New Year and I would like to give out some lucky money wallets to my friends and family! Look at the amount on the top of the envelope and draw the matching number of pennies inside.

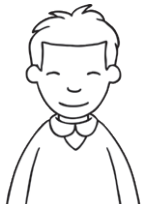

1p	4p	5p	7p	3p
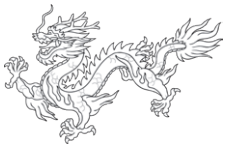	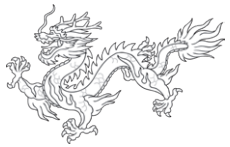	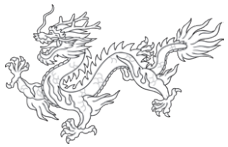	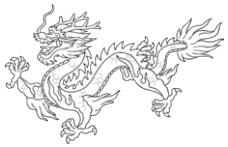	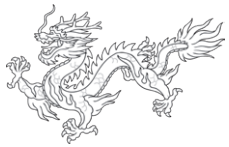

visit twinkl.com

2p	6p	10p	8p	9p
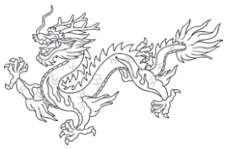	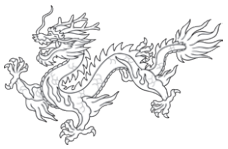	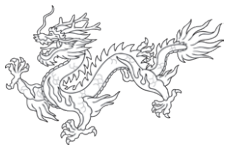	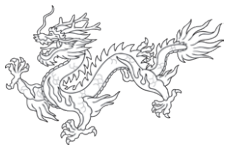	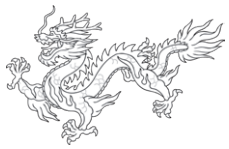

visit twinkl.com