Name .....

Date .....

Which components?

Some children made models of rooms in a house.
They used different components in each room.
Draw the correct circuit diagram for each room.

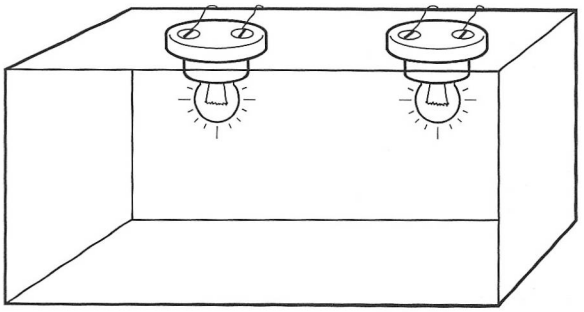

• two ceiling lights

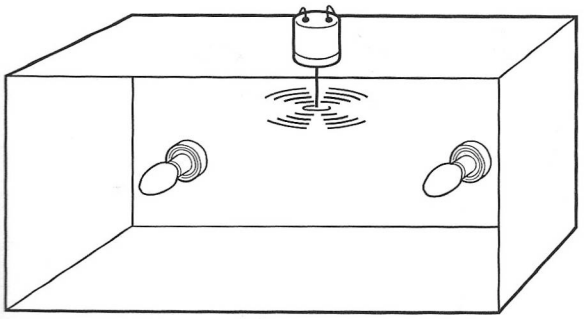

• a ceiling fan and wall lights

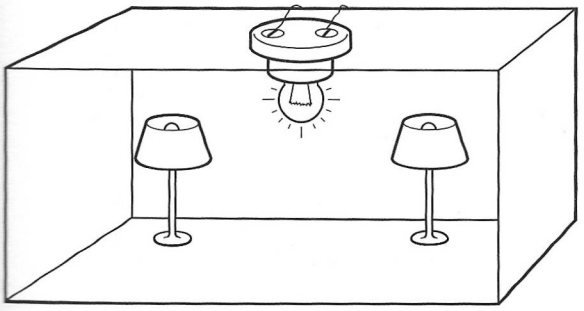

• a ceiling light and two standard lamps

Star Science Ginn and Co. 1997
Copying permitted for purchasing school only. This material is not copyright free.