White Rose Maths

Year 2 - Autumn - Block 4

Multiplication & Division

Which group of money is the odd one out?

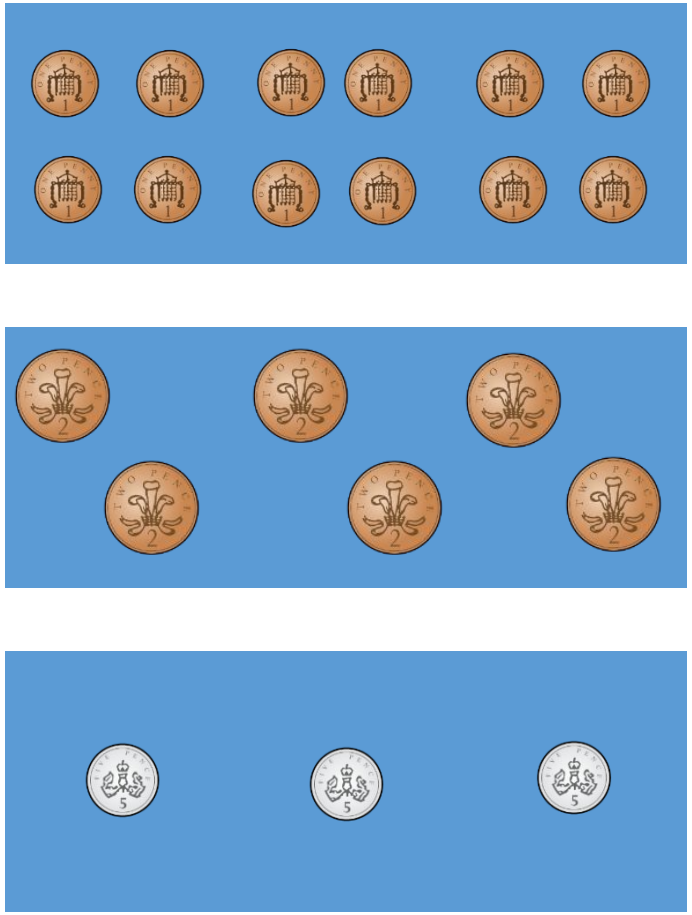

Explain why.

© White Rose Maths 2019

Sort into equal and unequal groups.

Equal Groups	Unequal Groups
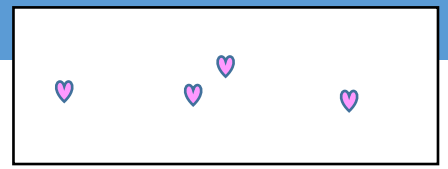	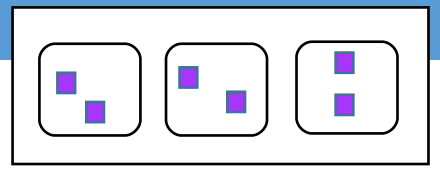
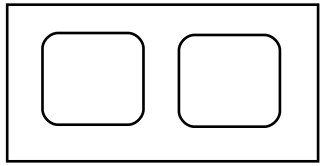	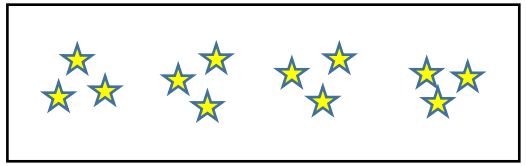

Create your own picture to go in each column.

© White Rose Maths 2019

Spot the mistake.

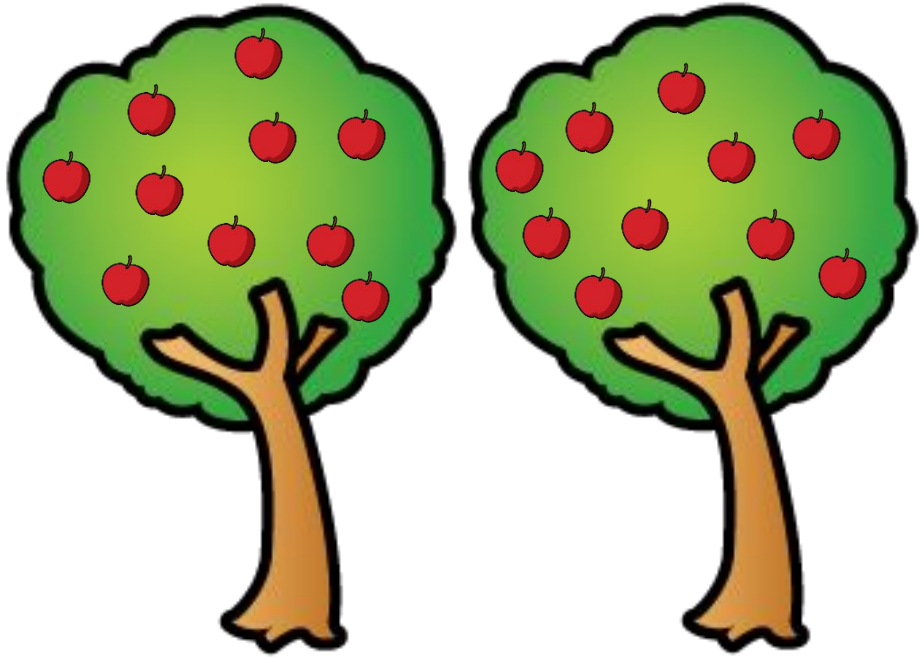

© White Rose Maths 2019

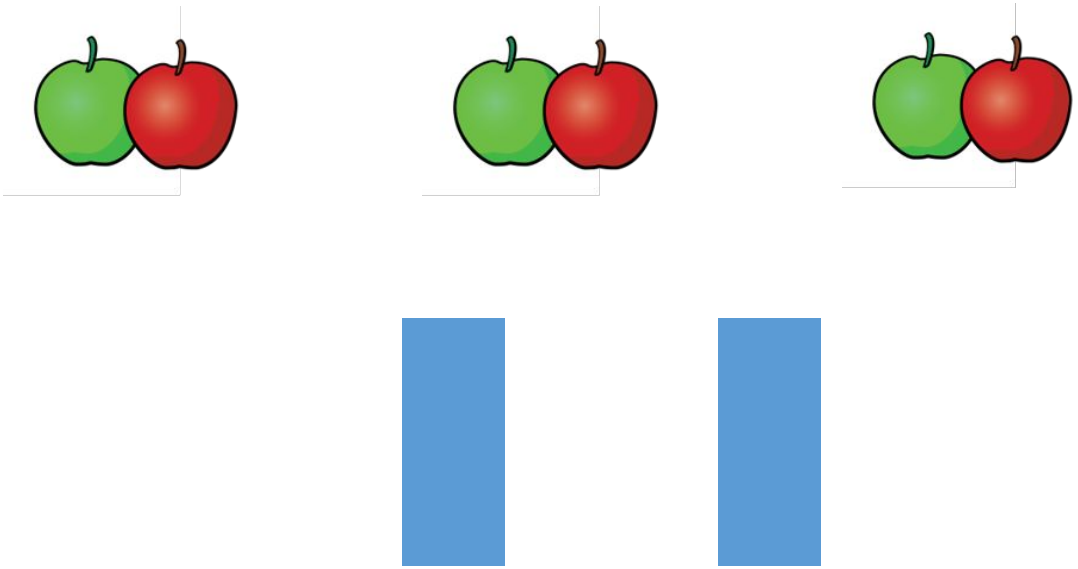

Has Eva shown the equal groups correctly?

Draw or use cubes to show what Eva should have done.

© White Rose Maths 2019

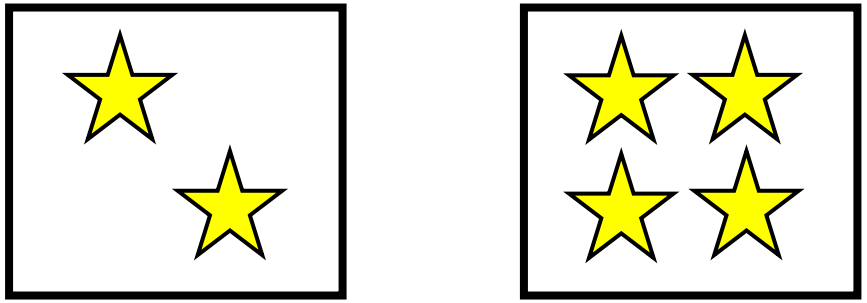

How can you make the groups equal?

© White Rose Maths 2019

Match the equal groups.

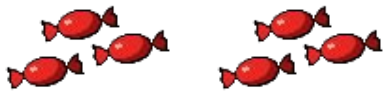

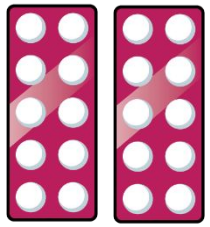

Three 5s

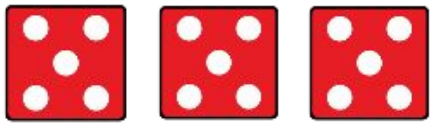

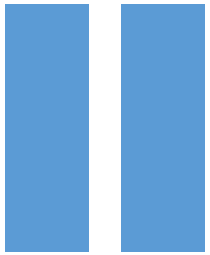

Two 10s

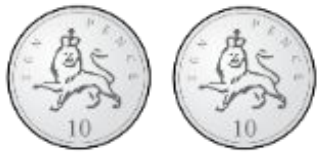

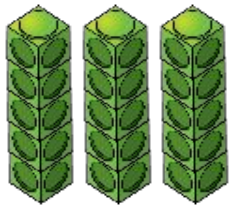

Two 3s

© White Rose Maths 2019

True or False?

5 5 2 2 2 2 2

Draw an image or use cubes to help you explain your answer.

© White Rose Maths 2019

Which one does not belong?

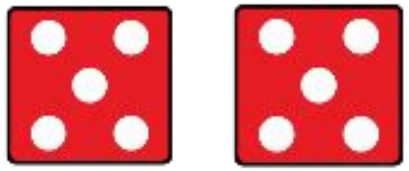

Two 5s

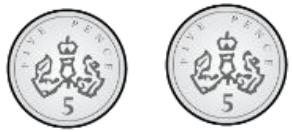

Ten

5 5

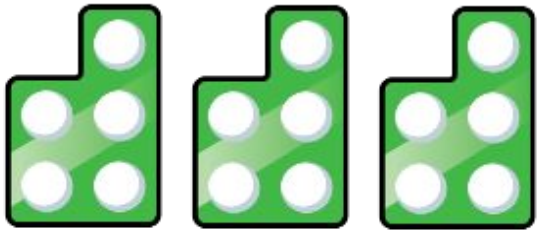

What do we need to change to make them all represent the same?

© White Rose Maths 2019

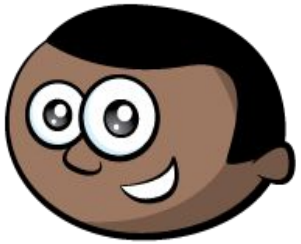

Is Mo correct? Explain why.

Draw an image to help you.

Mo

3 3 3 3 3

© White Rose Maths 2019

Use , or to make the statements correct.

. 3 5	. 5 5 5 5
. 2 2	. 2 2
. 10 2	. 5 5 5

© White Rose Maths 2019