Wed 6 Nov

BARVEMBER 2019

White Rose Maths

1

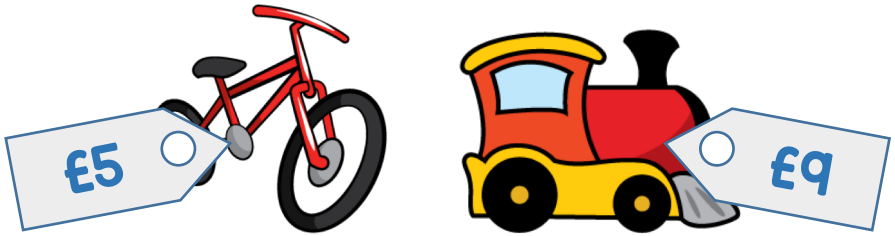

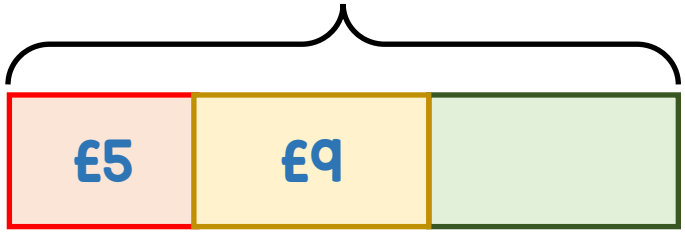

Lola has £20

She buys these items.

How much change does she get?

2

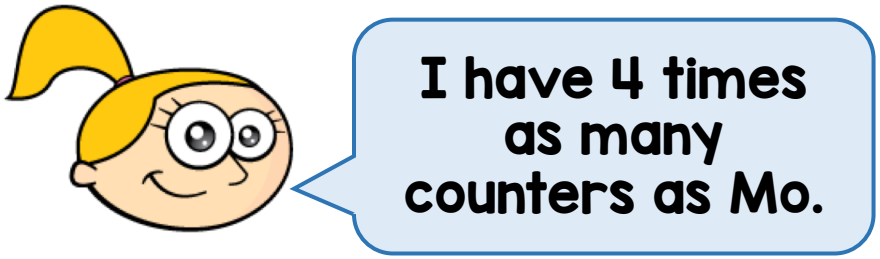

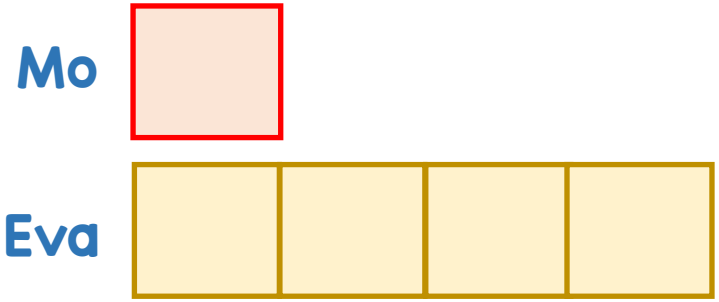

Eva and Mo have 40 counters in total.

How many counters do each of them have?