Wed 20 Nov

BARVEMBER 2019

White Rose Maths

1

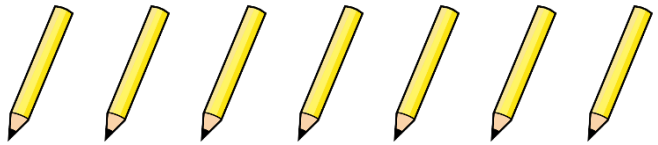

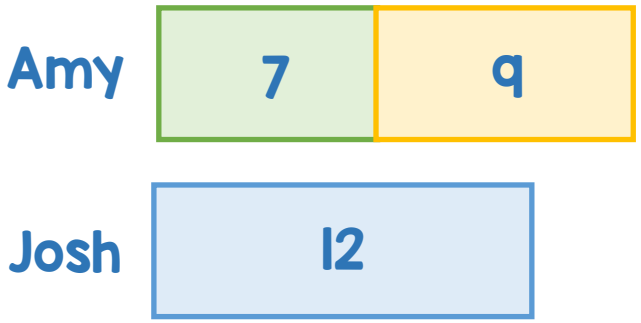

Amy has 7 pencils.

She buys 9 more pencils.

Josh has 12 pencils.

How many more pencils does Amy have than Josh?

2

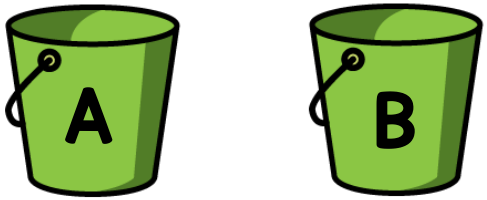

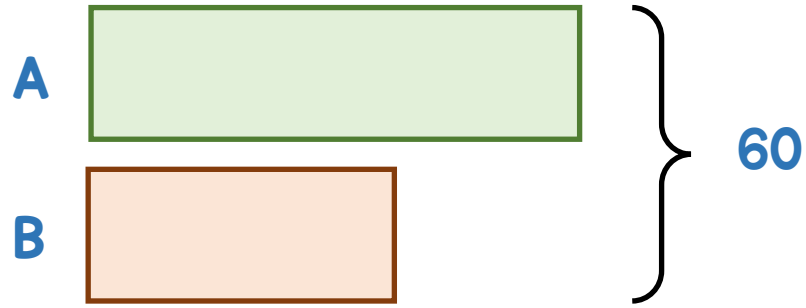

60 litres of water is shared between 2 buckets.

Bucket A contains 38 litres.

How many more litres are in bucket A than bucket B?