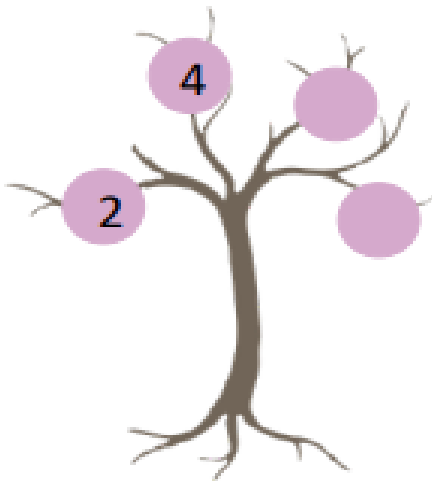


Doubling


Year 2 only
do A and B.

With each branch clockwise around the tree (starting on the furthest left), the number of fruit hanging on it doubles. Can you fill all of the spaces?

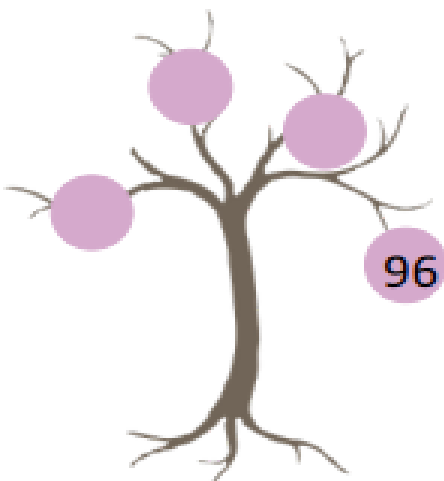
A



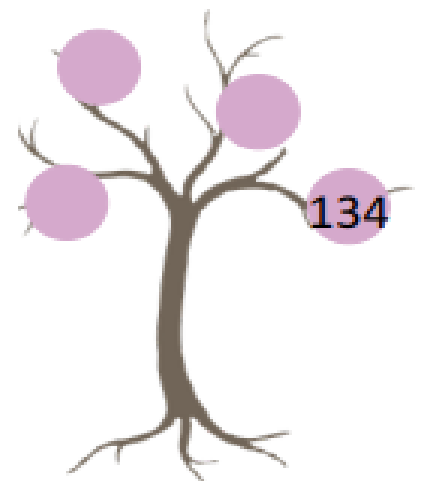
B



C



D



Challenge: Draw and create two of your own doubling trees just like the ones you have completed above. Try them out on a family member.